Reproductive system - exam questions

2012 - Higher

- What is contraception?
- Name one form of contraception.

2012 - Ordinary

- The **fusion** (joining) of the egg with the sperm is called
- There are many **methods of contraception**. Name one method.
- The **menstrual cycle** lasts about _____ days.

2011 - Higher

- Give **two** functions of the placenta.
- What is the function of the umbilical cord, which connects the baby to the placenta?

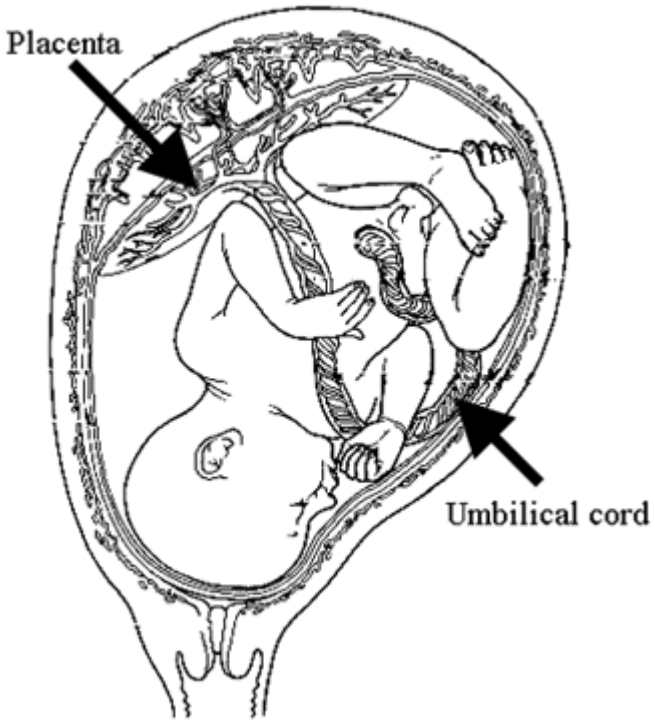

- Describe, briefly, four events that occur at the end of pregnancy (i.e. just before birth, at birth and just after birth).

2011 - Ordinary

- In the table write the letter **A** beside the **name** of the part labelled **A**.
- Write the letter **B** beside the name of the **gamete produced** by **B**.

2011 - Ordinary

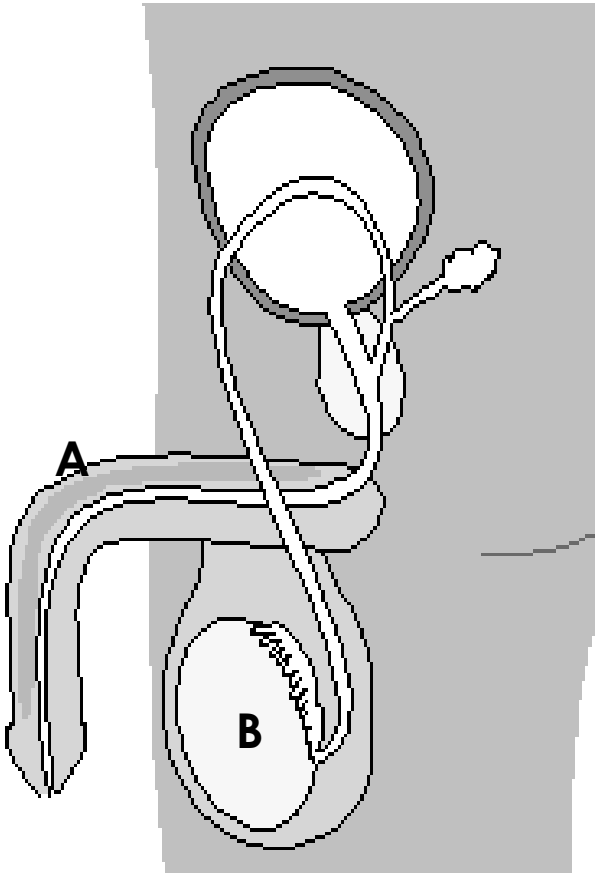

- In the table write the letter A beside the name of the part labelled A.
- Write the letter B beside the name of the gamete produced by B.

	Penis
	Ovary
	Sperm
	egg

2010 - Ordinary

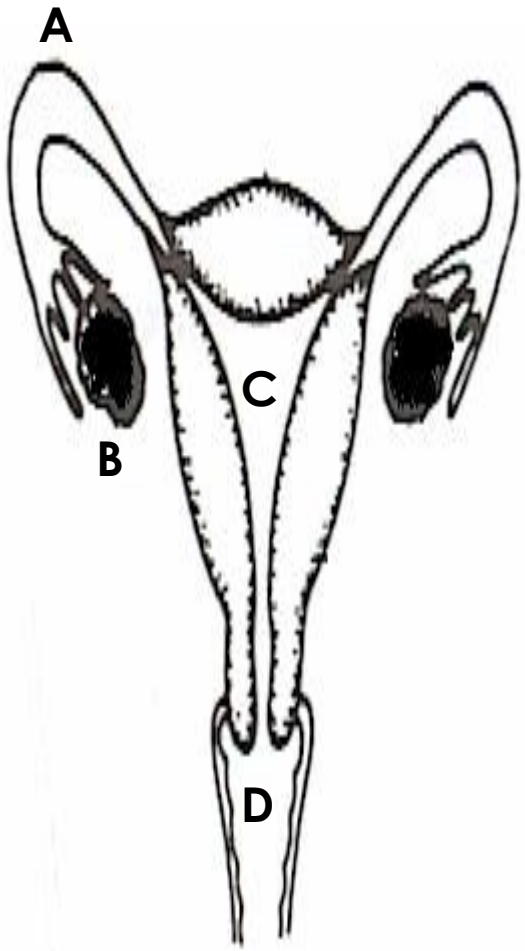

- An egg (female gamete) is released from the part labelled _____.
- The **fusion** (joining) of the egg with the sperm usually takes place in the part labelled _____.
- During **pregnancy** the baby develops in the part labelled _____.

2009 - Higher

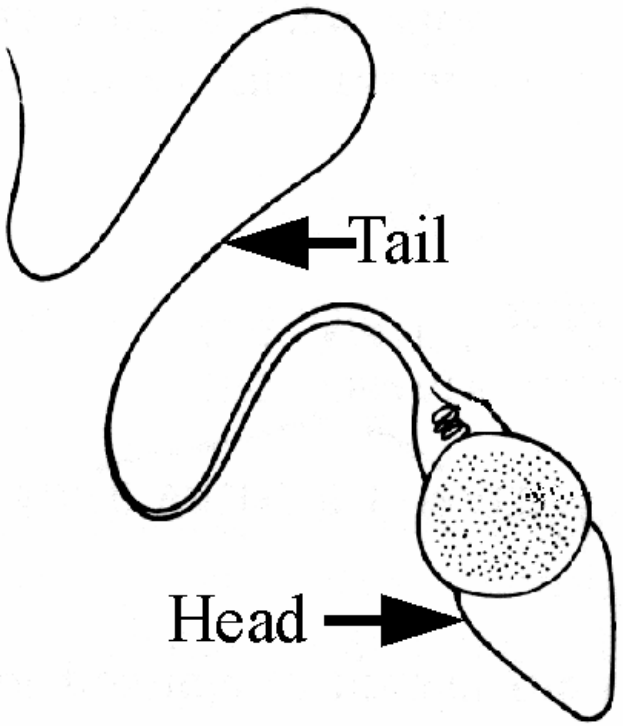

- Why does the sperm need to be able to swim?
- Where does fertilisation occur?

2009 - Ordinary

- In the table write the letter **A** beside the **name** of the part labelled **A**.

- Write the letter **B** beside the name of the **gamete produced** by **B**.

2009 - Ordinary

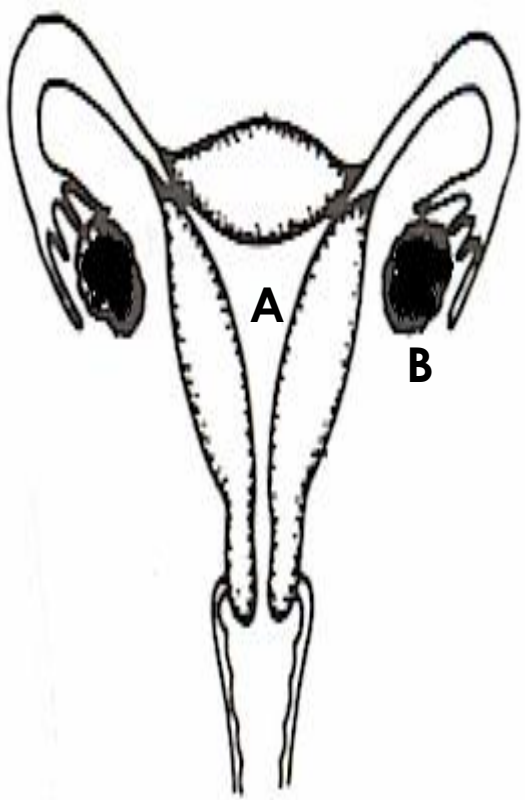

- In the table write the letter A beside the name of the part labelled A.

- Write the letter B beside the name of the gamete produced by B.

	Egg
	Ovary
	Sperm
	womb

2008 - Higher

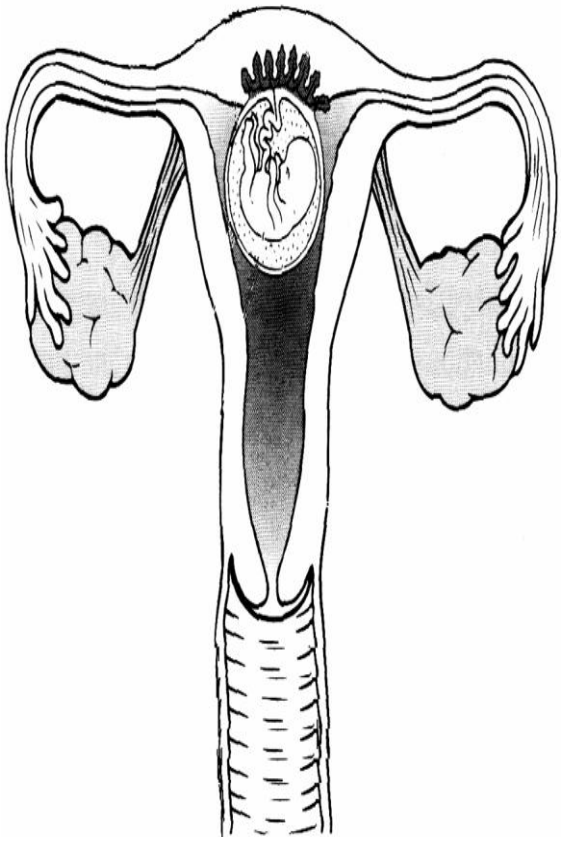

- The diagram shows a *human female's reproductive system with an eight week embryo (foetus)* which is clearly recognisable as human. The organs of the foetus are formed and will grow and mature for the next seven months.

- Mark clearly on the diagram, **using an arrow and the label *S***, ***where the semen*** (liquid containing sperm) ***was released*** into the female.

- Mark clearly on the diagram, **using an arrow and the label *F***, ***where fertilization*** took place.

- Explain the term ***fertilisation***.

- State **two *events*** that occur ***in the hours before birth*** and **one *event*** that takes place shortly ***after the baby is born***.

2007 - Ordinary

- In the table on the right write the letter **A** beside the name of **the part** labelled **A**.
- Write the letter **B** beside the name of a **substance produced** by **B**.

2007 - Ordinary

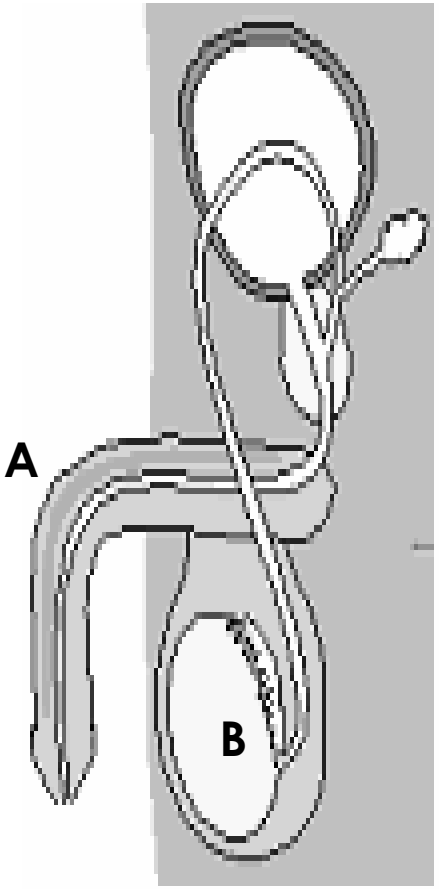

- In the table on the right write the letter A beside the name of the part labelled A.

- Write the letter B beside the name of a substance produced by B.

	Egg
	Penis
	Testes
	sperm

2006 - Higher

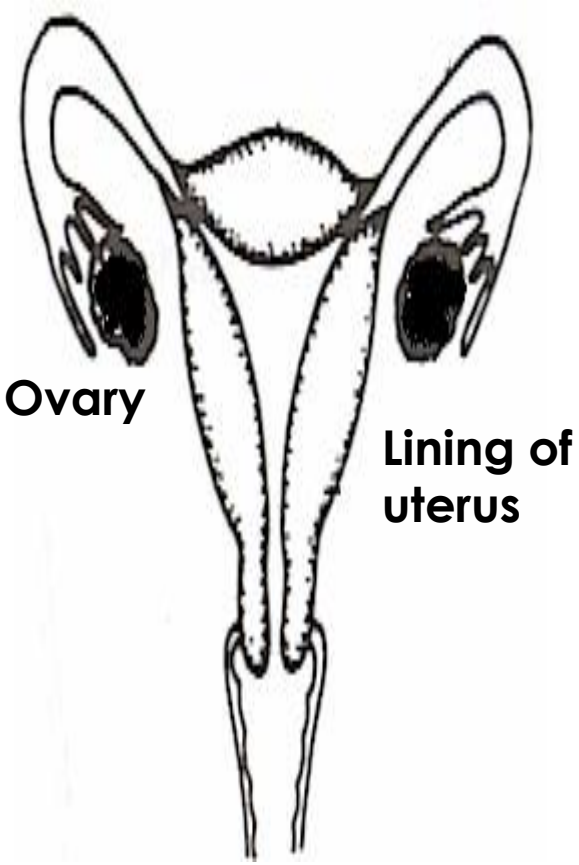

- The diagram shows the female reproductive system during the ***fertile period*** of the menstrual cycle.
- What happens in the ovary during this time?
- What happens to the lining of the uterus during this time?

2006 - Ordinary

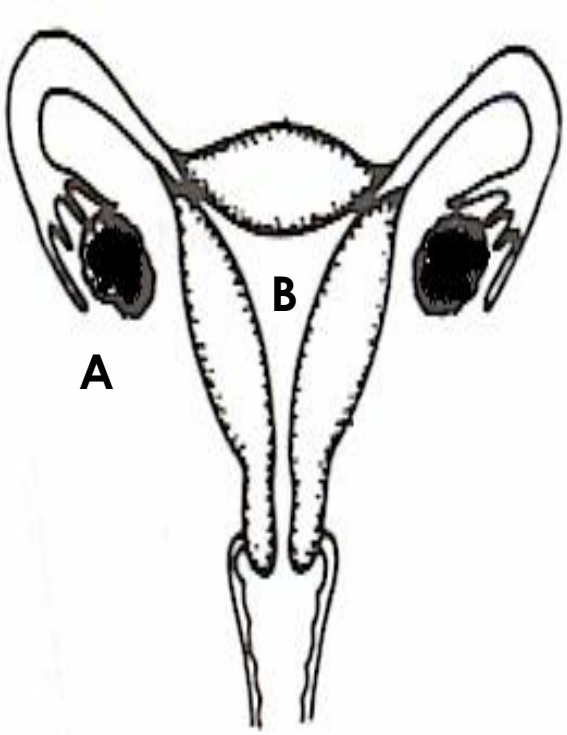

- **Name** the parts of the female reproductive system labelled **A** and **B** in the diagram on the right.