States of Matter Exam Questions

2011 - Ordinary

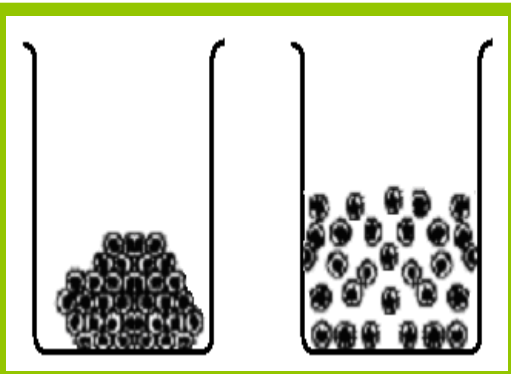

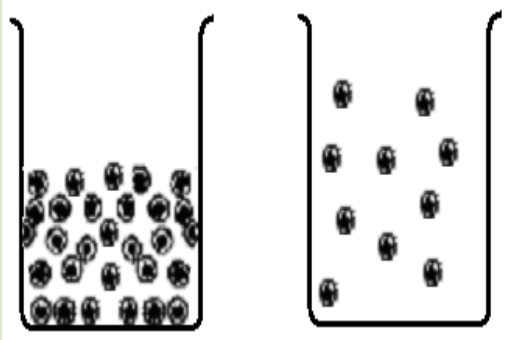

In the table write the letter **M** beside the diagram which shows **melting**.

Write the letter **B** beside the diagram which shows **boiling (evaporation)**.

2010 - Ordinary

Water exists in the three states of **solid**, **liquid** and **gas**.

In the table write **S** opposite the solid.

What word describes the change of state from a solid to a liquid?

_____

	Steam
	Water
	Ice

2009 - Higher

There are three states of matter: solid, liquid and gas.

Give ***one property*** that liquids and gases ***have in common***

_____

Give ***one property*** in which liquids and gases ***differ***.

_____

2009 - Ordinary

The three states of matter are **solid**, **liquid** and **gas**.

In the table write the letter **L** beside the arrangement of particles in a **liquid**.

Write the letter **G** beside the arrangement of particles in a **gas**.

	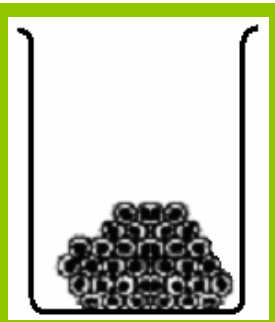
	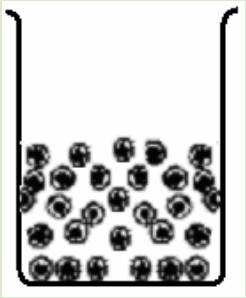
	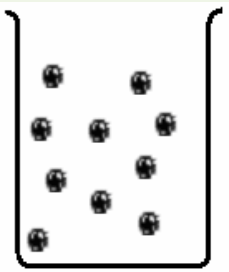

2007 - Ordinary

In the table write the letter **S** beside the arrangement of particles in a **solid**.

Write the letter **G** beside the arrangement of particles in a **gas**.

	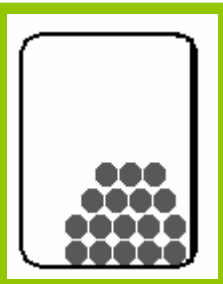
	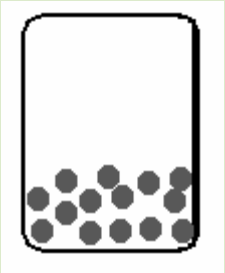
	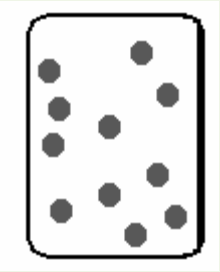

2006 - Higher

Give One property of a gas

_____

Give One property of a solid

_____