The Microscope Exam Questions

2012 - Ordinary

	Lamp
	Arm
	Eyepiece
	Focus Wheel
	Base
	To magnify
	To focus
	To hold sample

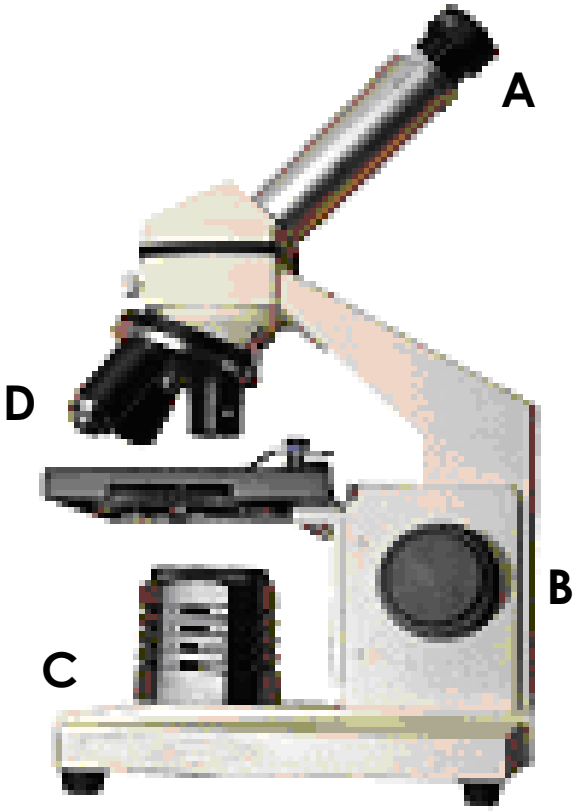

2012 - Ordinary

Write the letter **A** beside the **name** of the part labelled **A**.

Write the letter **B** beside the **name** of the part labelled **B**.

Write the letter **C** beside the **name** of the part labelled **C**.

Write the letter **F** beside the **function** of the part labelled **D**.

Name the part of the microscope that you would place the slide on for viewing._____

2012 – Ordinary

Iodine stain is sometimes added to a piece of onion skin when preparing a slide of plant cells.

Why is the iodine used?

_____

_____

2011 - Ordinary

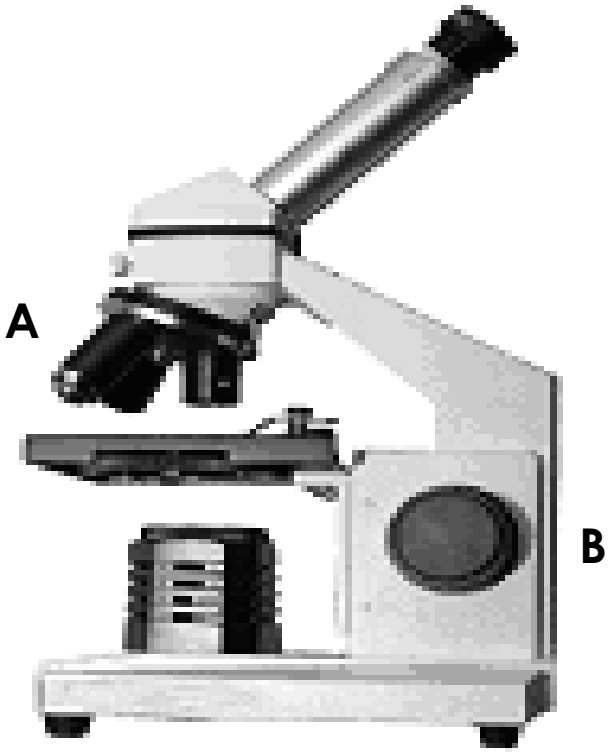

Write the letter **A** beside the **function** of the part labelled **A**.

Write the letter **B** beside the **function** of the part labelled **B**.

	Magnifying
	Focusing

2009 - Higher

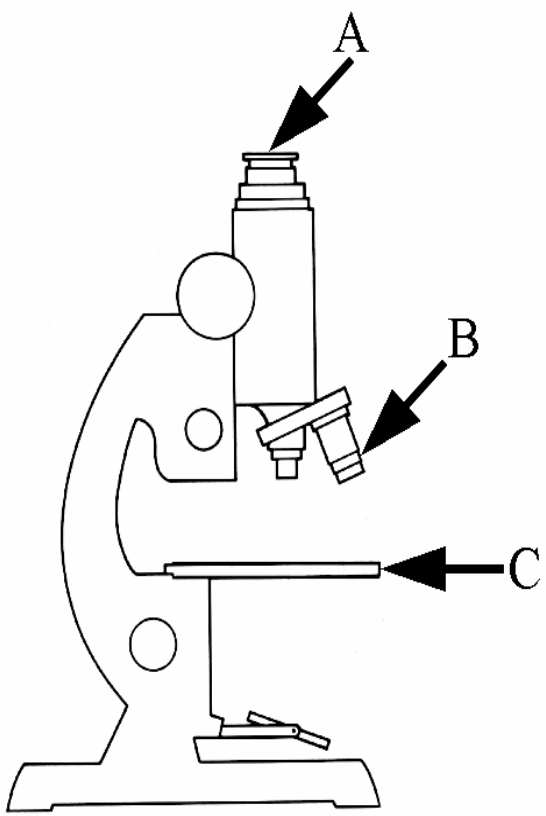

What is the ***combined function*** of **A** and **B**?

Name the ***part labelled C*** in the diagram.

2008 - Ordinary

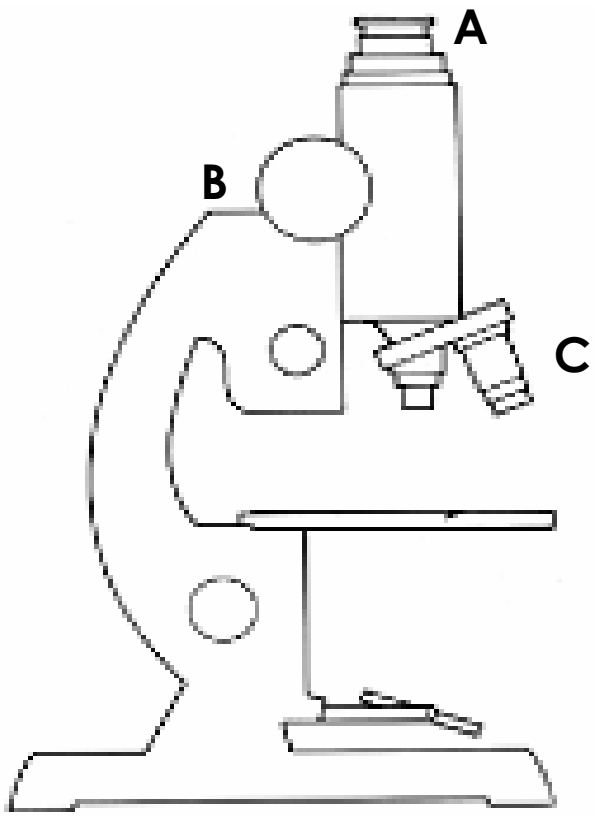

	Lens
	Lamp
	Eye piece
	Focus wheel
	Base
	To focus
	To magnify

2008 - Ordinary

In the table write the letter **A** beside the **name** of the **part** labelled **A**.

In the table write the letter **B** beside the **name** of the **part** labelled **B**.

In the table write the letter **C** beside the **name** of the **part** labelled **C**.

In the table write the letter **F** beside the **function** of the **part** labelled **B**.

2007 – Ordinary

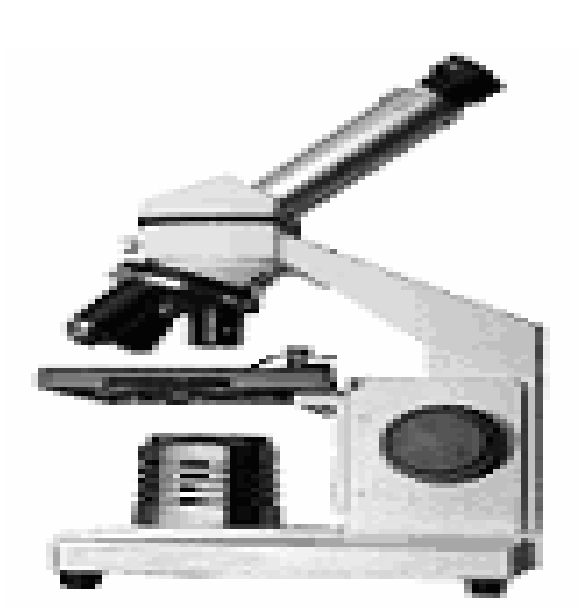

The picture shows a piece of laboratory equipment.

Name the piece of equipment.

_____

Give one **use** of this piece of equipment.

_____

2006 - Higher

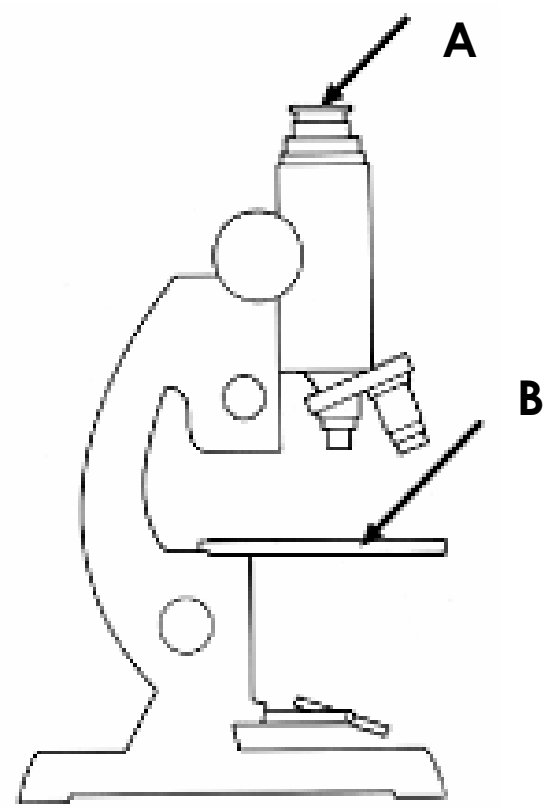

What are the ***functions*** of parts labelled **A *and* B**?

Function of A

_____

_____

Function of B

_____

_____

2006 - Higher

Onion epidermis is a tissue only one cell thick. It is used in school laboratories on microscope slides to investigate plant cell structure using a microscope.

Describe how to ***prepare a microscope slide*** from a plant tissue.

_____

_____

_____

_____

_____